Worksheet 05.01 - Flowcharts

Name .....

Class .....

Question 1

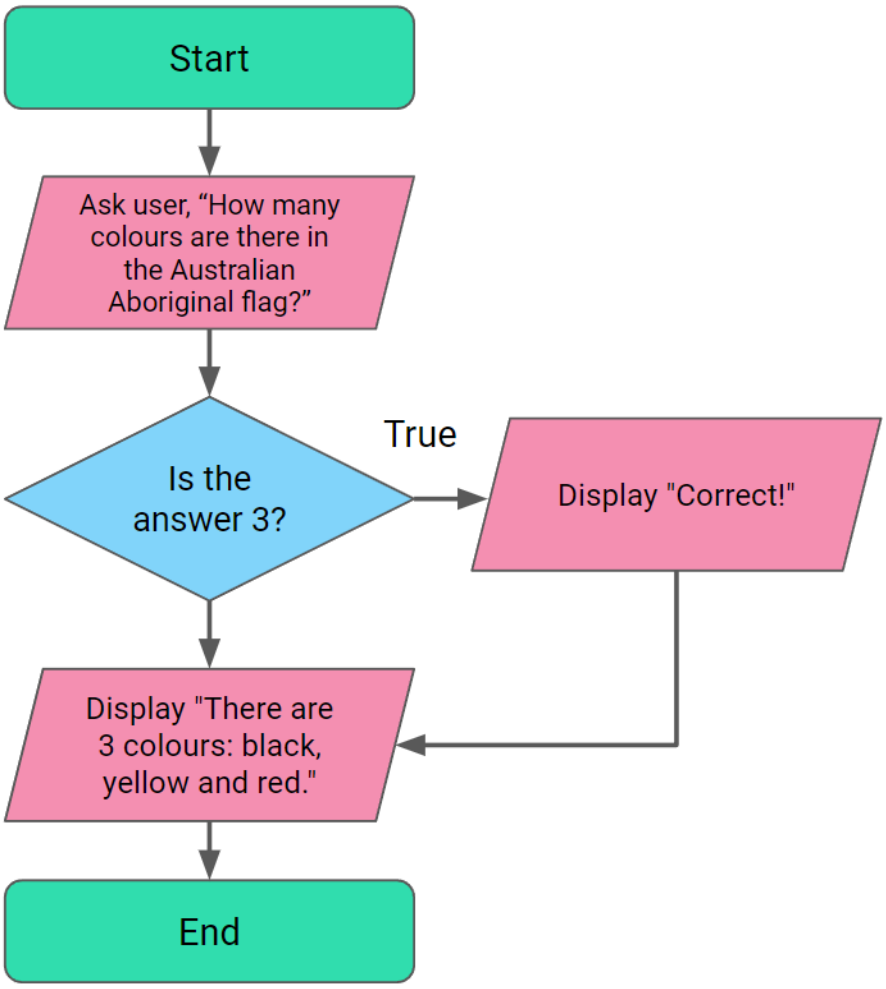

Examine the flowchart below:

Complete the Python code below to represent the flowchart:

```
colours = input("How many colours are there in the Aboriginal Australian flag?")

if ____________________________

    print ____________________________

print ____________________________
```

Now complete **Coding Task 05.012 - Colours in the Flag** on the Lesson Web Page.

License Information - These CS in Schools lessons plans, worksheets, and other materials were created by Toan Huynh and Hugh Williams. They are licensed under a Creative Commons Attribution-ShareAlike 4.0 International License.

Question 2

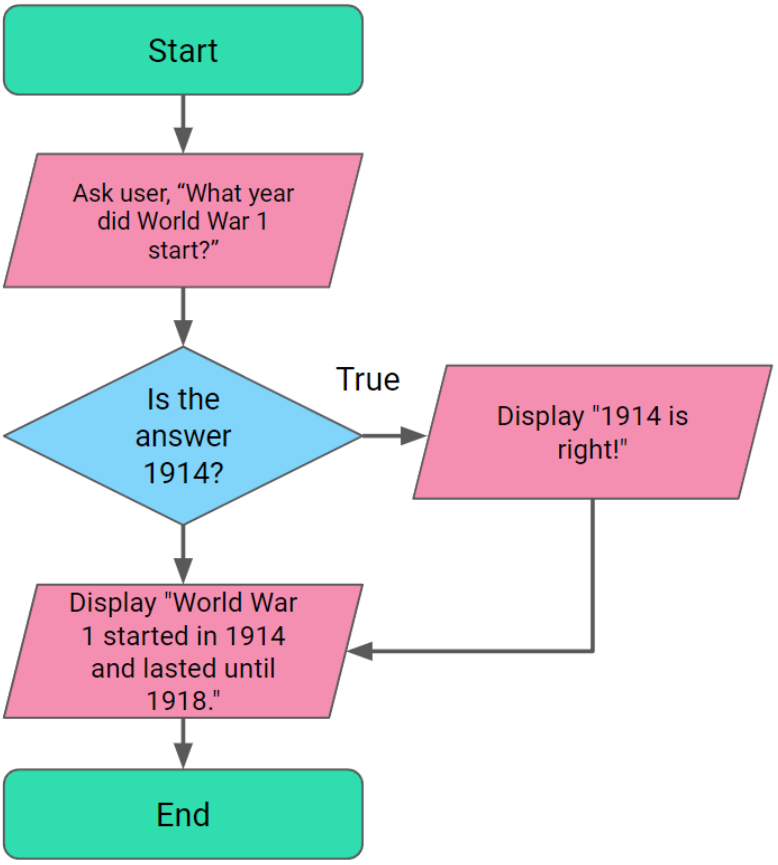

Examine the flowchart below:

Write the Python code to represent the flowchart:

Now complete **Coding Task 05.02 - A History Quiz** on the Lesson Web Page.

License Information - These CS in Schools lessons plans, worksheets, and other materials were created by Toan Huynh and Hugh Williams. They are licensed under a Creative Commons Attribution-ShareAlike 4.0 International License.

Question 3

It's now your turn to design your own question and answer quiz!

In the space below, draw a flowchart to represent your own question and answer quiz:

Write the Python code to represent the flowchart:

Now complete **Coding Task 05.03 - Your Own Quiz** on the Lesson Web Page.

License Information - These CS in Schools lessons plans, worksheets, and other materials were created by Toan Huynh and Hugh Williams. They are licensed under a Creative Commons Attribution-ShareAlike 4.0 International License.